Compter les côtés

Prénom: _____ Date: _____

Compte les côtés de chaque forme. Écris le nombre.

1

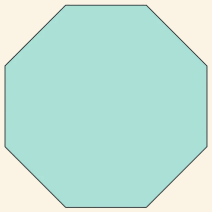

2

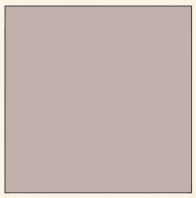

3

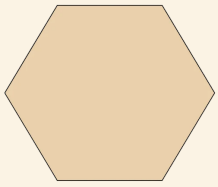

4

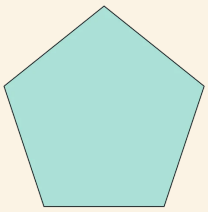

5

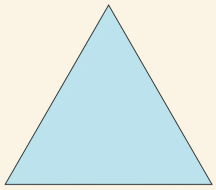

6

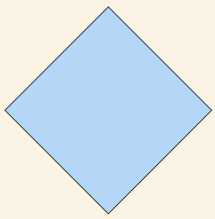