Combien d'axes de symétrie ?

Prénom: _____ Date: _____

Écris combien d'axes de symétrie a chaque forme.

1

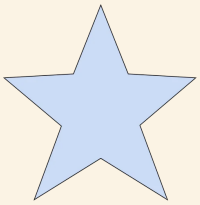

2

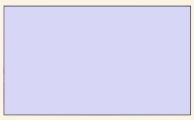

3

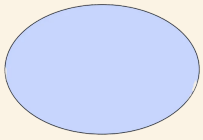

4

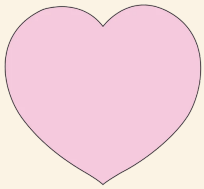

5

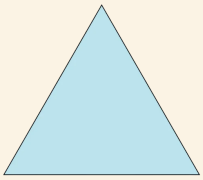

6

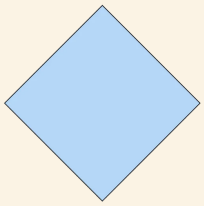