


Chaud ou froid ?

Prénom: _____ Date: _____


★ Lis chaque thermomètre. Écris la température qu'il montre.

1




A thermometer with a scale from 0 to 40 in increments of 5. The red liquid level is at 15. To the right of the thermometer is a dashed rectangular box for writing the temperature.

2



A thermometer with a scale from 0 to 40 in increments of 5. The red liquid level is at 35. To the right of the thermometer is a dashed rectangular box for writing the temperature.

3



A thermometer with a scale from 0 to 40 in increments of 5. The red liquid level is at 10. To the right of the thermometer is a dashed rectangular box for writing the temperature.