Tours de cubes

Prénom: _____ Date: _____

Compte tous les cubes de chaque tour. Écris le total.

1

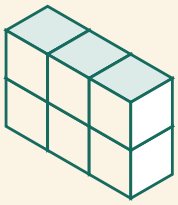

2

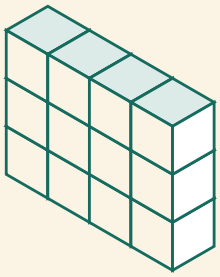

3

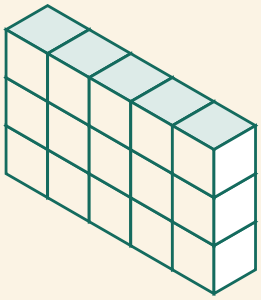

4

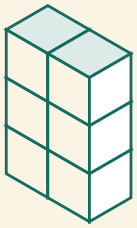