Groupes rusés

Prénom: _____ Date: _____

Compte les groupes égaux. Finis la multiplication.

1

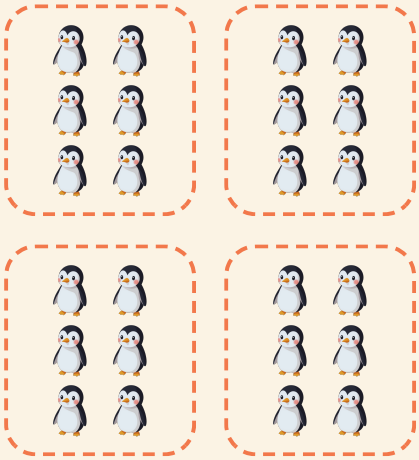

$4 \times 6 =$ ☐

2

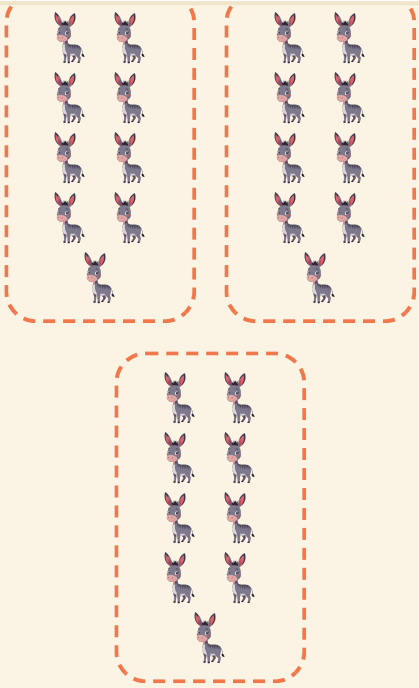

$3 \times 9 =$ ☐

3

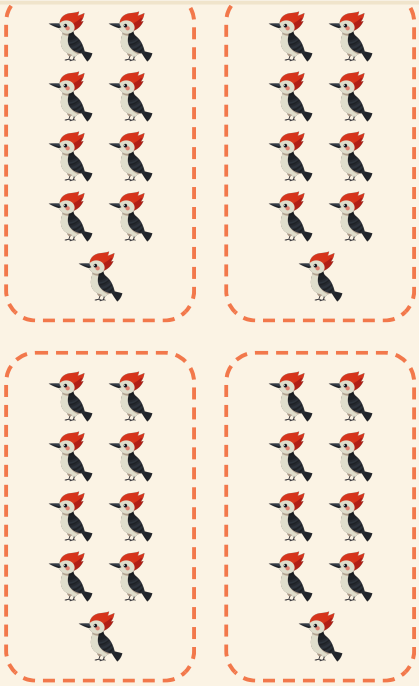

$4 \times 9 =$ ☐

4

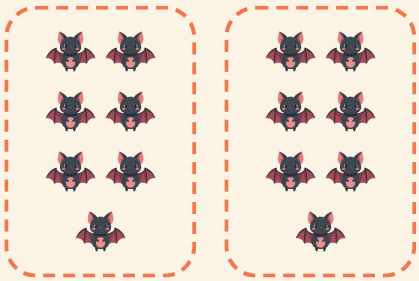

$2 \times 7 =$ ☐