Additionner encore

Prénom: _____ Date: _____

Chaque anneau contient la même quantité. Termine l'addition.

1

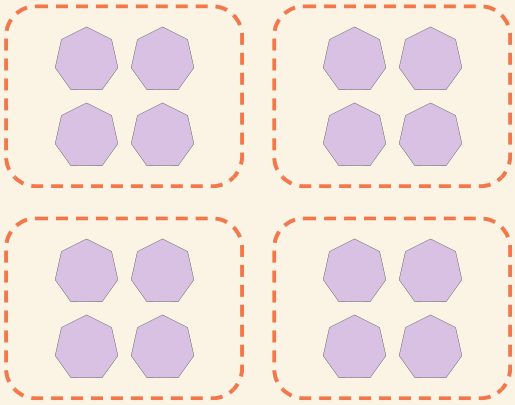

4 + 4 + 4 + 4 = ☐

2

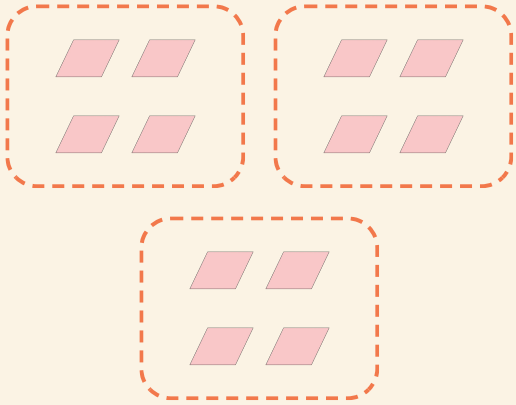

4 + 4 + 4 = ☐

3

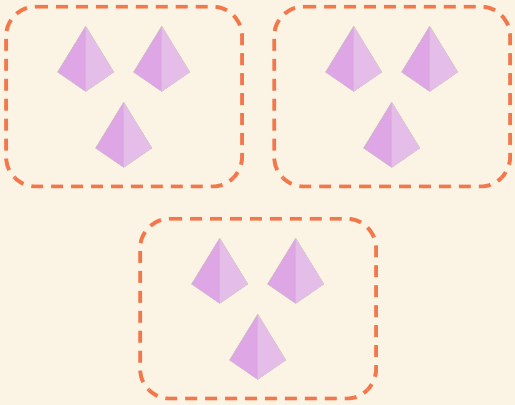

3 + 3 + 3 = ☐

4

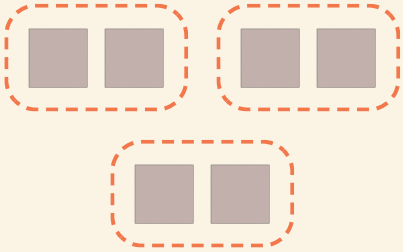

2 + 2 + 2 = ☐