Le facteur manquant

Prénom: _____ Date: _____

Regarde le quadrillage. Écris le facteur manquant.

1

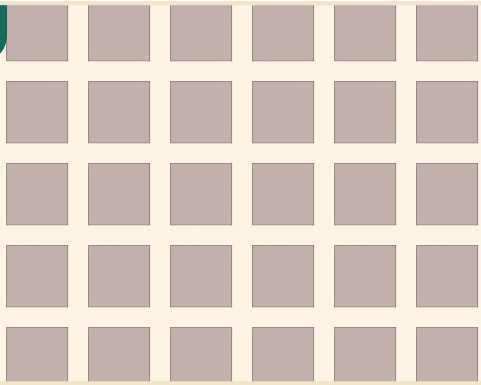

☐ × 6 = 30

2

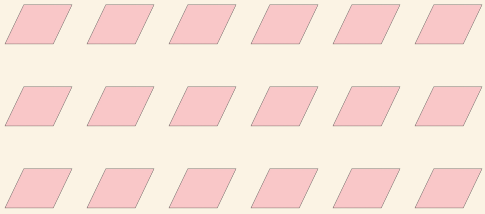

☐ × 6 = 18

3

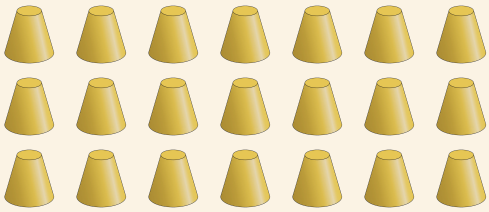

☐ × 7 = 21

4

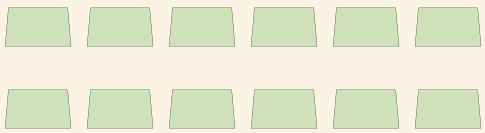

☐ × 6 = 12