Groupes faciles

Prénom: _____ Date: _____

Compte les groupes égaux. Finis la multiplication.

1

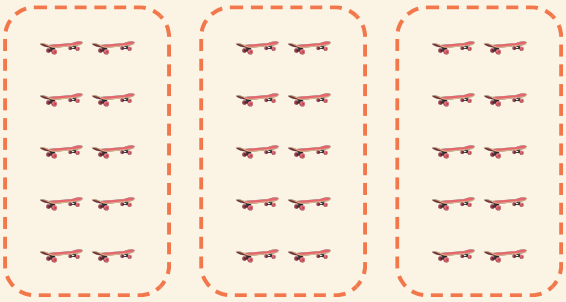

$3 \times 10 =$ ☐

2

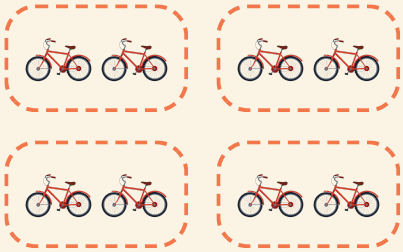

$4 \times 2 =$ ☐

3

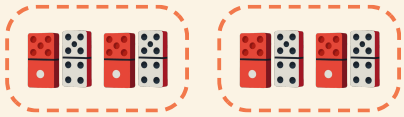

$2 \times 2 =$ ☐

4

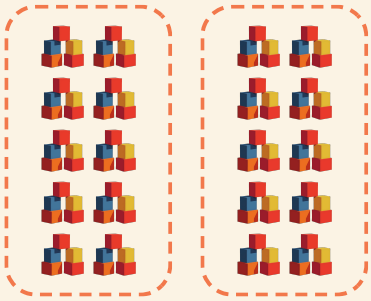

$2 \times 10 =$ ☐