Maggiore, minore o uguale?

Nome: _____ Data: _____

Confronta i due gruppi. Cerchia il simbolo giusto.

1

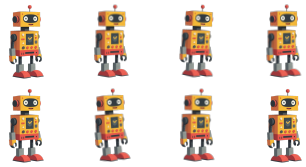

> = <

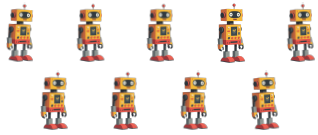

2

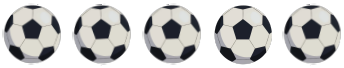

> < =

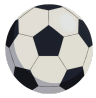

3

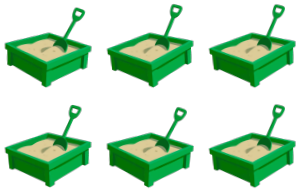

< = >

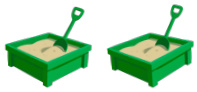

4

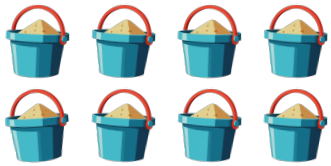

> = <

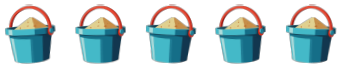