


Decine e unità

Nome: _____ Data: _____

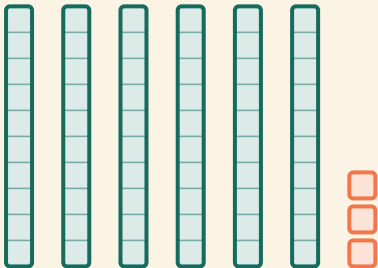
★ Conta le decine e le unità. Scrivi il numero.

1




A row of 9 vertical rods, each divided into 10 equal segments. To the right of the rods are 7 small squares, arranged in a 3x2 grid with one square at the bottom right.

2



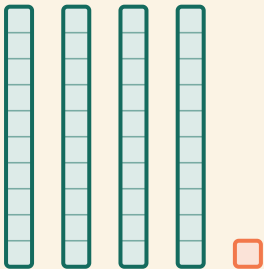
A row of 6 vertical rods, each divided into 10 equal segments. To the right of the rods are 3 small squares arranged vertically.

3



A row of 5 vertical rods, each divided into 10 equal segments. To the right of the rods is 1 small square.

4



A row of 4 vertical rods, each divided into 10 equal segments. To the right of the rods is 1 small square.