# Leggi i blocchi

Nome: _____ Data: _____

Conta le centinaia, le decine e le unità. Scrivi il numero che mostrano.

**1**

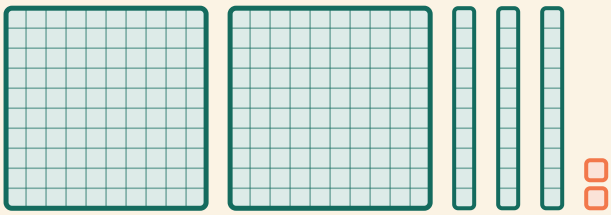

**2**

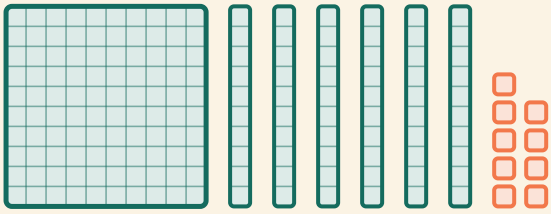

**3**

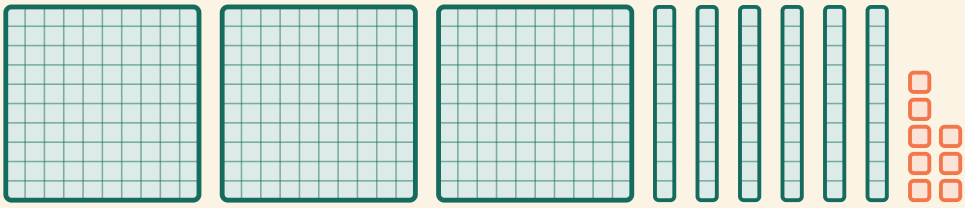

**4**

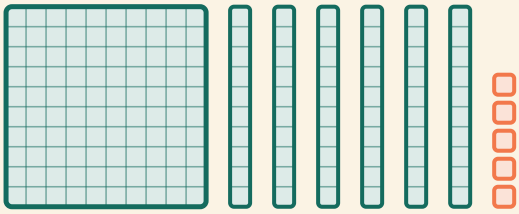