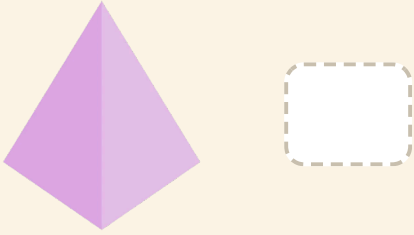


Conta le facce

Nome: _____ Data: _____

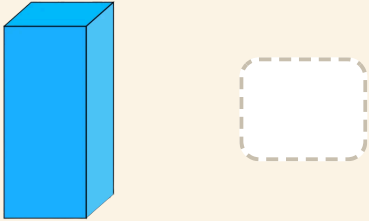
★ Scrivi quante facce piatte ha ogni solido.

1



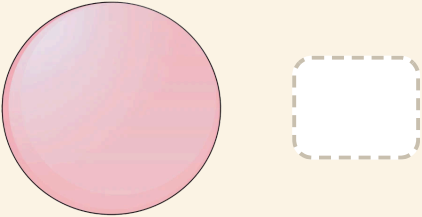
A purple pyramid is shown next to a dashed square box for counting its flat faces.

2




A blue rectangular prism is shown next to a dashed square box for counting its flat faces.

3



A red sphere is shown next to a dashed square box for counting its flat faces.

4



A purple cube is shown next to a dashed square box for counting its flat faces.