Quanti assi di simmetria?

Nome: _____ Data: _____

Scrivi quanti assi di simmetria ha ogni forma.

1

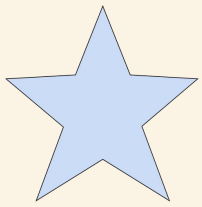

2

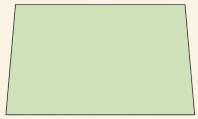

3

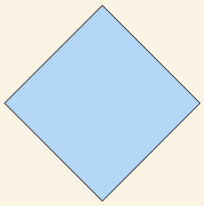

4

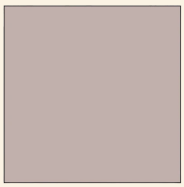

5

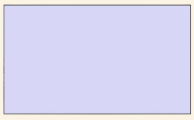

6

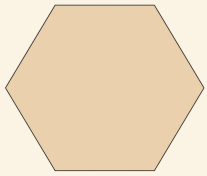