Conta i lati

Nome: _____ Data: _____

Conta i lati di ogni forma. Scrivi il numero.

1

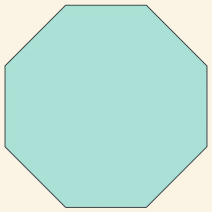

2

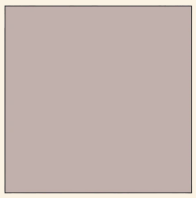

3

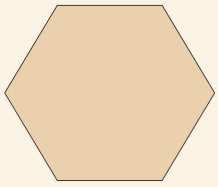

4

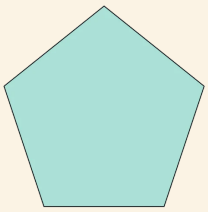

5

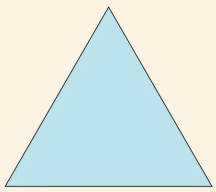

6

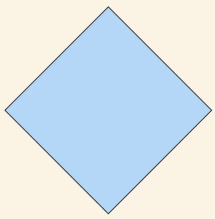