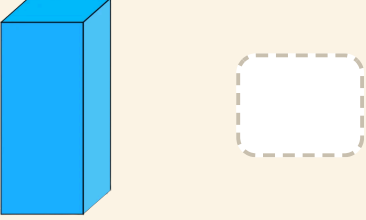


# Conta le facce

Nome: \_\_\_\_\_ Data: \_\_\_\_\_

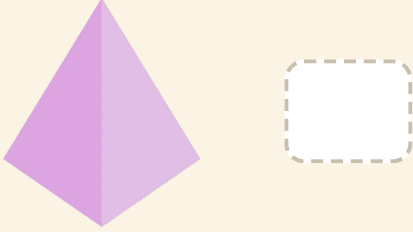
★ Scrivi quante facce piatte ha ogni solido.

1




A blue rectangular prism is shown on the left. To its right is a dashed square box for writing the answer.

2



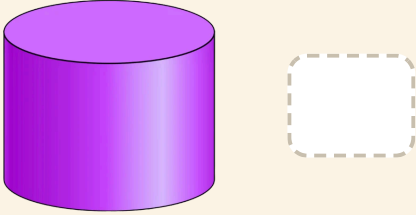
A purple square pyramid is shown on the left. To its right is a dashed square box for writing the answer.

3



A blue cube is shown on the left. To its right is a dashed square box for writing the answer.

4



A purple cylinder is shown on the left. To its right is a dashed square box for writing the answer.