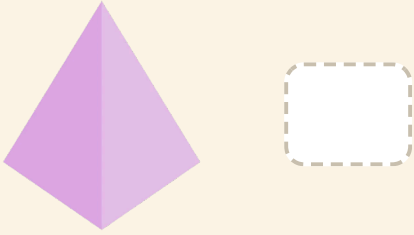


Conta gli spigoli

Nome: _____ Data: _____

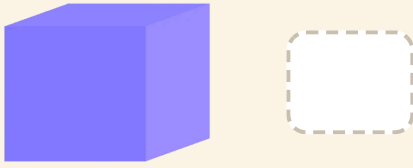
★ Scrivi quanti spigoli ha ogni solido.

1



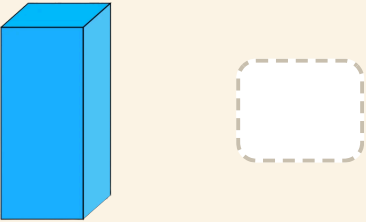
A purple pyramid is shown on the left. To its right is a dashed rectangular box intended for the student to write the number of edges of the pyramid.

2



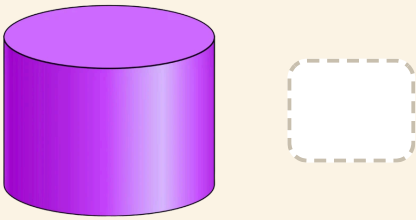
A blue cube is shown on the left. To its right is a dashed rectangular box intended for the student to write the number of edges of the cube.

3



A blue rectangular prism is shown on the left. To its right is a dashed rectangular box intended for the student to write the number of edges of the prism.

4



A purple cylinder is shown on the left. To its right is a dashed rectangular box intended for the student to write the number of edges of the cylinder.