Cammina sul bordo

Nome: _____ Data: _____

Conta i lati unitari attorno a ogni rettangolo. Scrivi il perimetro.

1

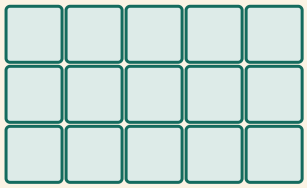

2

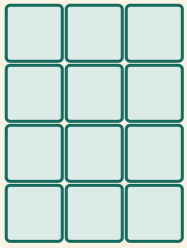

3

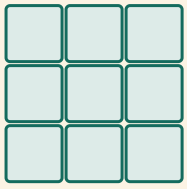

4

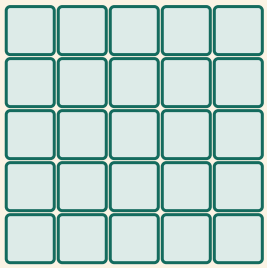