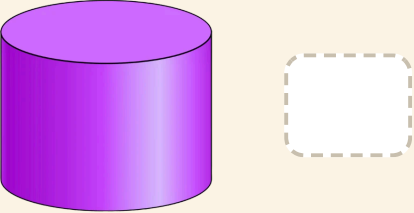


# Conta le facce

Nome: \_\_\_\_\_ Data: \_\_\_\_\_

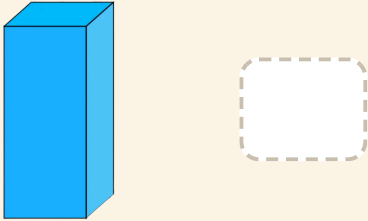
★ Scrivi quante facce piatte ha ogni solido.

1




A purple cylinder is shown next to a dashed square box for counting its flat faces.

2



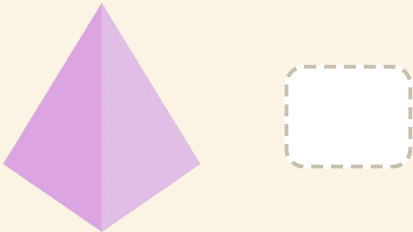
A blue rectangular prism is shown next to a dashed square box for counting its flat faces.

3



A blue cube is shown next to a dashed square box for counting its flat faces.

4



A purple pyramid is shown next to a dashed square box for counting its flat faces.