


# Cammina sul bordo

Nome: \_\_\_\_\_ Data: \_\_\_\_\_


★ Conta i lati unitari attorno a ogni rettangolo. Scrivi il perimetro.

1




A 4x6 grid of light blue squares is shown on the left. To its right is a dashed white rounded rectangle, intended for the student to write the perimeter.

2



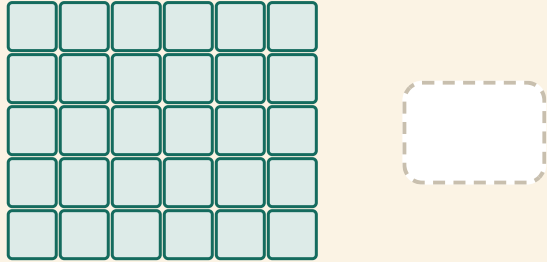
A 4x3 grid of light blue squares is shown on the left. To its right is a dashed white rounded rectangle, intended for the student to write the perimeter.

3



A 3x7 grid of light blue squares is shown on the left. To its right is a dashed white rounded rectangle, intended for the student to write the perimeter.

4



A 5x6 grid of light blue squares is shown on the left. To its right is a dashed white rounded rectangle, intended for the student to write the perimeter.