Terzi e quarti

Nome: _____ Data: _____

Colora la frazione di ogni forma.

1

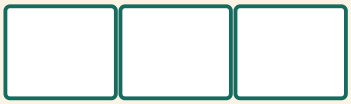

$\frac{2}{3}$ →

2

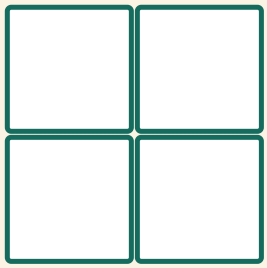

$\frac{2}{4}$ →

3

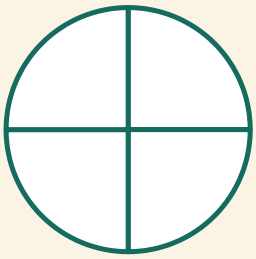

$\frac{1}{4}$ →

4

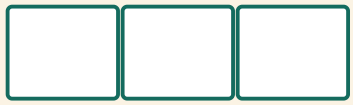

$\frac{1}{3}$ →