Terzi e quarti

Nome: _____ Data: _____

Colora la frazione di ogni forma.

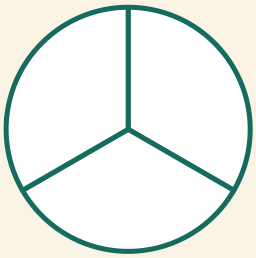

1

$\frac{2}{3}$ →

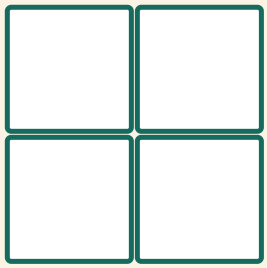

2

$\frac{1}{4}$ →

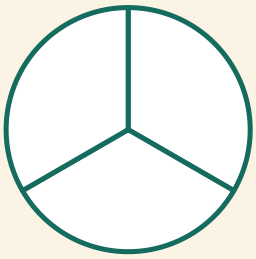

3

$\frac{1}{3}$ →

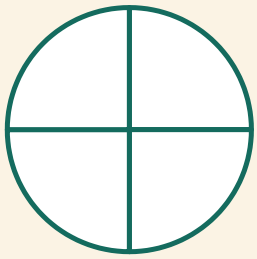

4

$\frac{2}{4}$ →