Metà e metà

Nome: _____ Data: _____

Colora la metà di ogni forma.

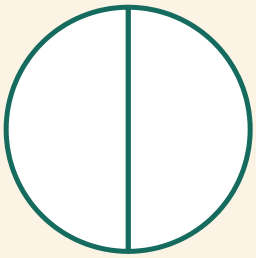

1

$\frac{1}{2}$ →

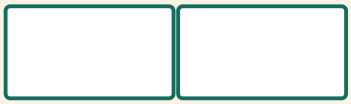

2

$\frac{1}{2}$ →

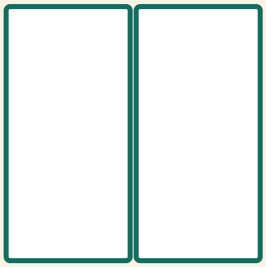

3

$\frac{1}{2}$ →

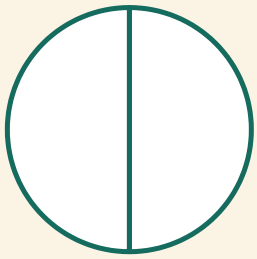

4

$\frac{1}{2}$ →