Nomina la frazione

Nome: _____ Data: _____

Scrivi la frazione che mostrano le parti colorate.

1

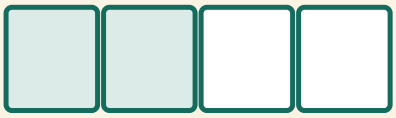

2

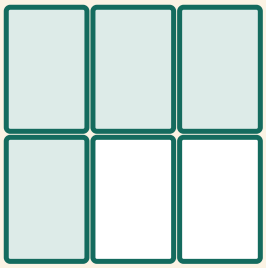

3

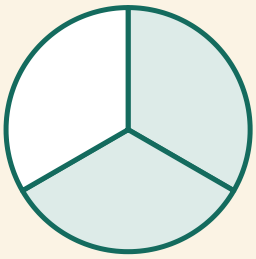

4

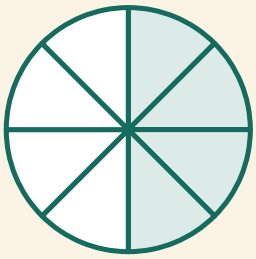