


I quarti d'ora

Nome: _____ Data: _____

★ Leggi ogni orologio. Cerchia l'ora giusta.


1



3:45 9:15 9:30

The clock shows the hour hand between 9 and 10, and the minute hand pointing to 3.


2



3:40 8:15 8:30

The clock shows the hour hand between 8 and 9, and the minute hand pointing to 3.


3



3:05 1:15 1:30

The clock shows the hour hand between 1 and 2, and the minute hand pointing to 3.

4



11:45 6:55 11:30

The clock shows the hour hand between 11 and 12, and the minute hand pointing to 6.