Torri di cubi

Nome: _____ Data: _____

Conta tutti i cubi di ogni torre. Scrivi il totale.

1

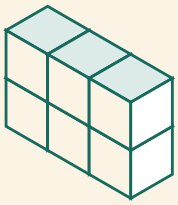

2

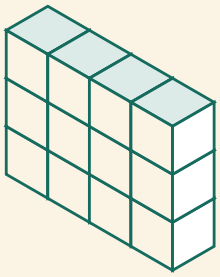

3

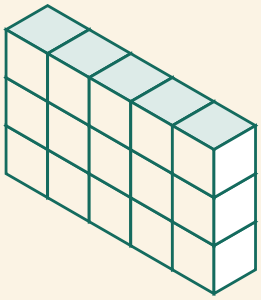

4

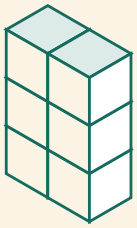