Gruppi difficili

Nome: _____ Data: _____

Conta i gruppi uguali. Completa la moltiplicazione.

1

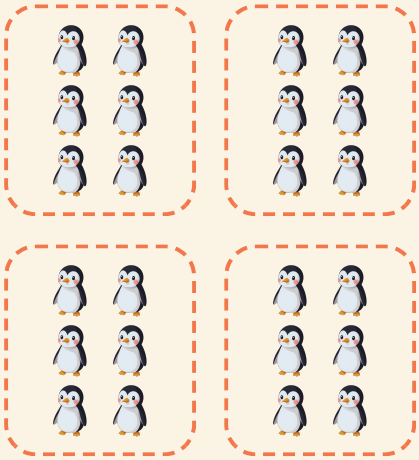

4 × 6 = ☐

2

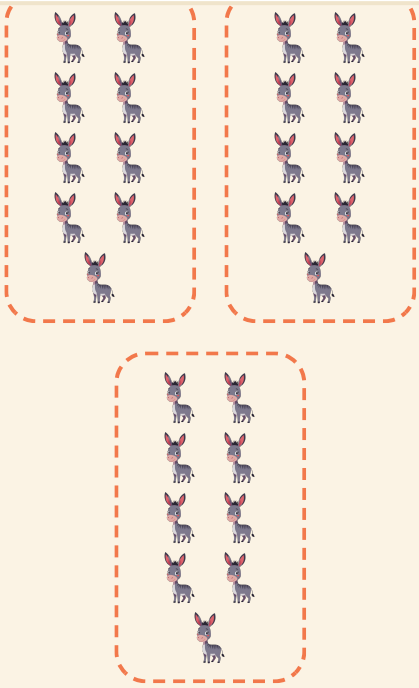

3 × 9 = ☐

3

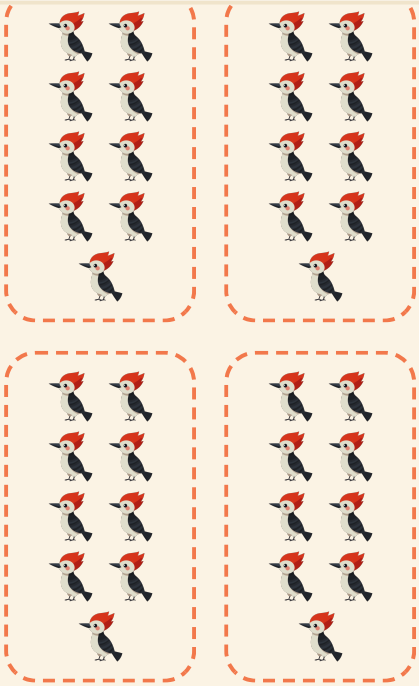

4 × 9 = ☐

4

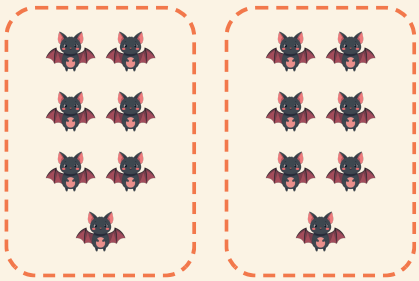

2 × 7 = ☐