Addiziona di nuovo

Nome: _____ Data: _____

Ogni cerchio ha la stessa quantità. Completa l'addizione.

1

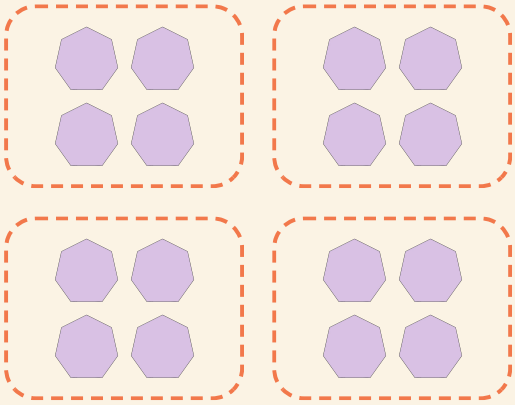

4 + 4 + 4 + 4 = ☐

2

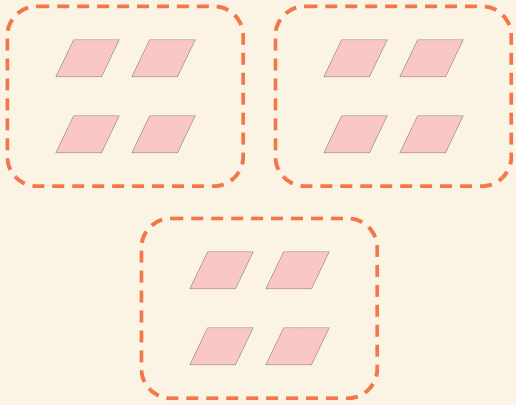

4 + 4 + 4 = ☐

3

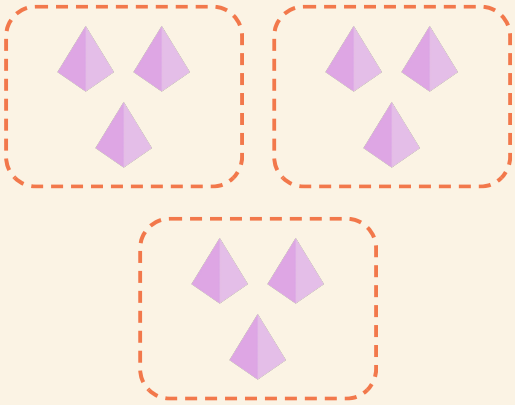

3 + 3 + 3 = ☐

4

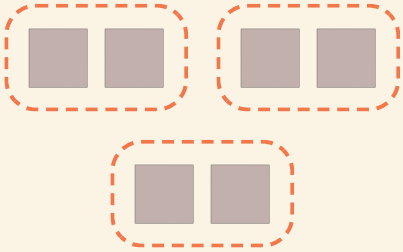

2 + 2 + 2 = ☐