Dividi equamente

Nome: _____ Data: _____

Dividi il mucchio in parti uguali nei contenitori. Scrivi quanti ne tocca a ognuno.

1

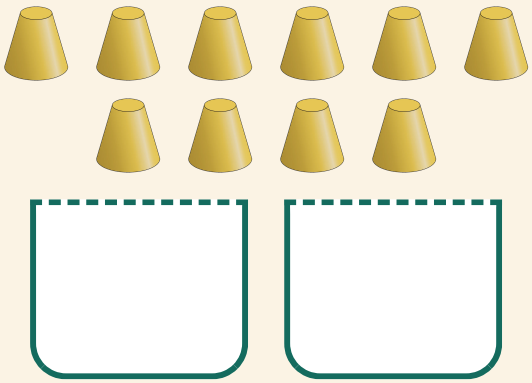

10 ÷ 2 = ☐

2

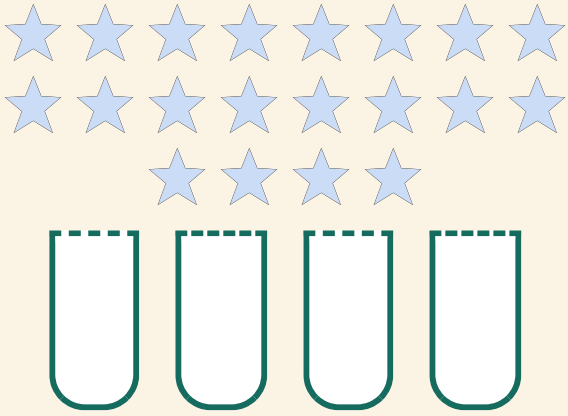

20 ÷ 4 = ☐

3

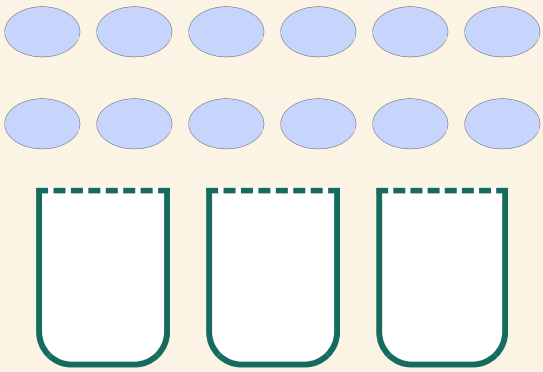

12 ÷ 3 = ☐

4

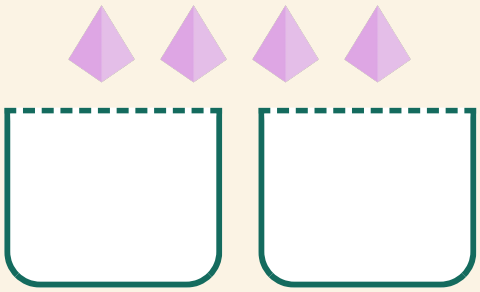

4 ÷ 2 = ☐