Il fattore mancante

Nome: _____ Data: _____

Guarda lo schieramento. Scrivi il fattore mancante.

1

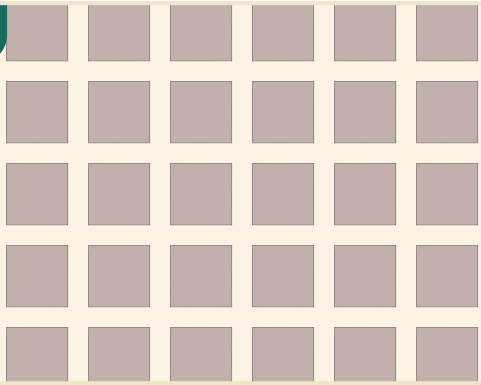

☐ × 6 = 30

2

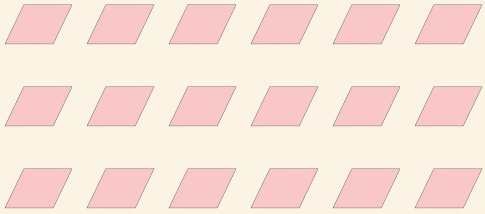

☐ × 6 = 18

3

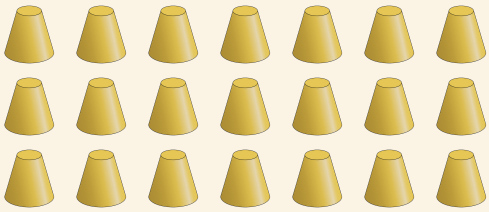

☐ × 7 = 21

4

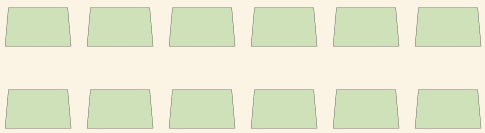

☐ × 6 = 12