# Dividi tutto

Nome: _____ Data: _____

Dividi il mucchio in parti uguali nei contenitori. Scrivi quanti ne tocca a ognuno.

**1**

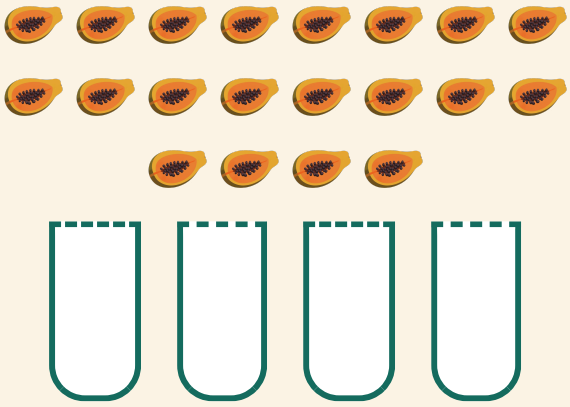

20 ÷ 4 = ☐

**2**

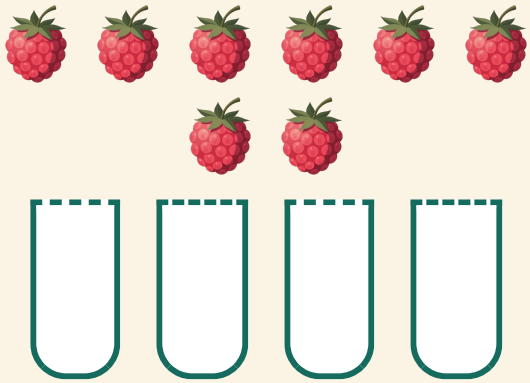

8 ÷ 4 = ☐

**3**

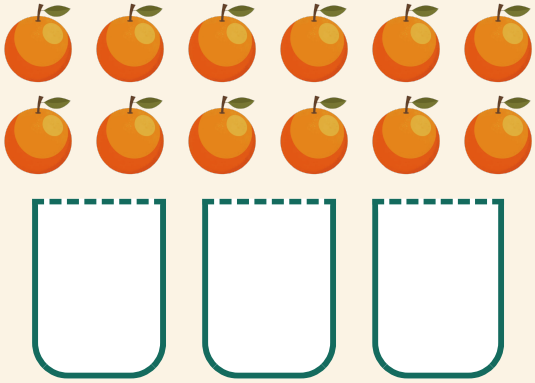

12 ÷ 3 = ☐

**4**

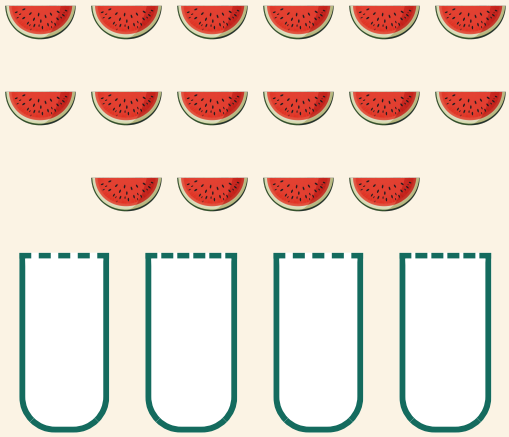

16 ÷ 4 = ☐