Noem die breuk

Naam: _____ Datum: _____

Schrijf de breuk op die de gekleurde delen tonen.

1

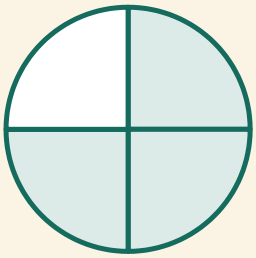

2

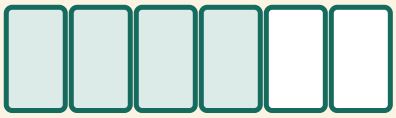

3

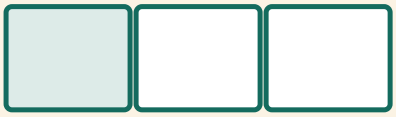

4

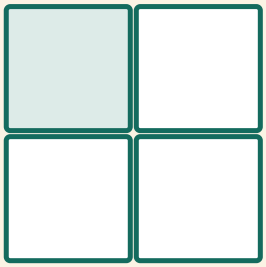