Kleur de breuk

Naam: _____ Datum: _____

Kleur het juiste aantal delen om elke breuk te tonen.

1

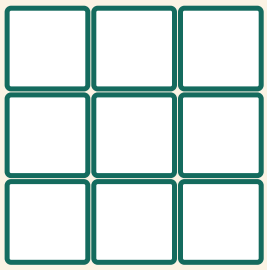

$\frac{3}{9}$ →

2

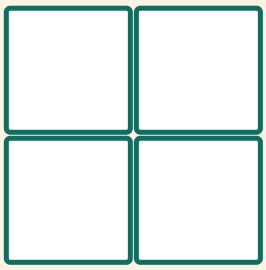

$\frac{3}{4}$ →

3

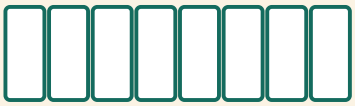

$\frac{6}{8}$ →

4

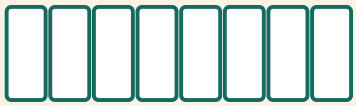

$\frac{7}{8}$ →

5

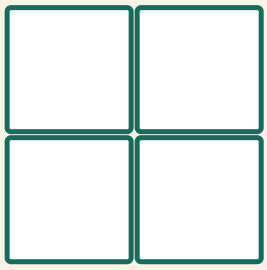

$\frac{2}{4}$ →

6

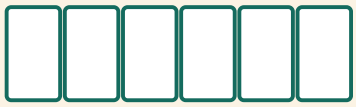

$\frac{5}{6}$ →