Lees de blokken

Naam: _____ Datum: _____

Tel de honderdtallen, tientallen en eenheden. Schrijf het getal op dat ze tonen.

1

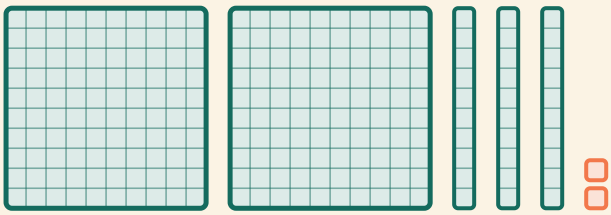

2

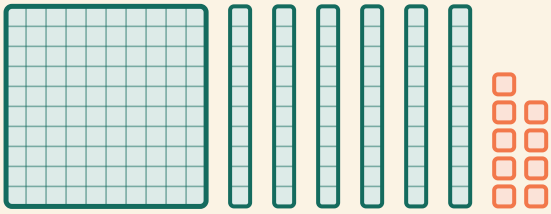

3

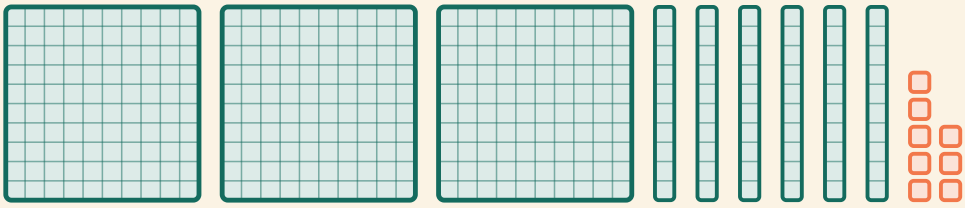

4

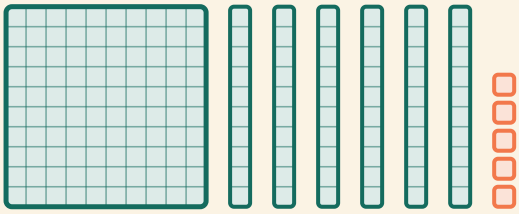