Lastige groepen

Naam: _____ Datum: _____

Tel de gelijke groepen. Maak de keersom af.

1

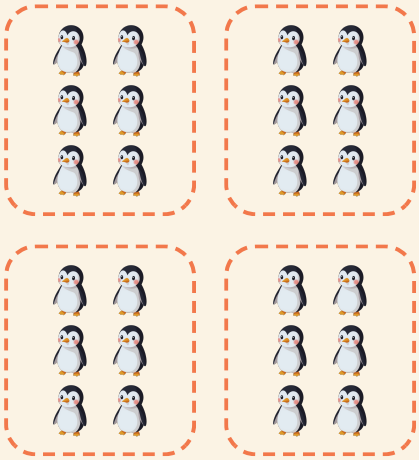

4 × 6 = ☐

2

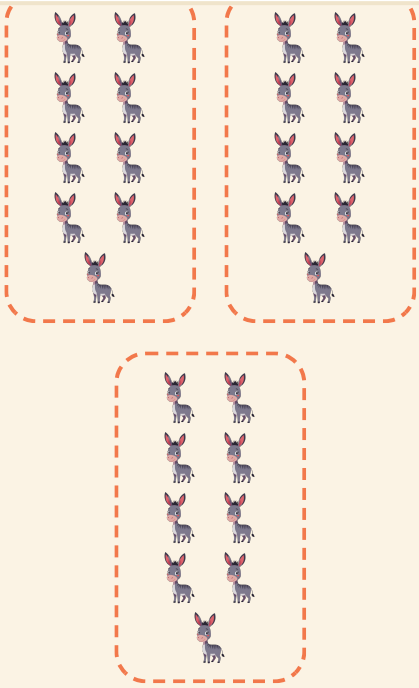

3 × 9 = ☐

3

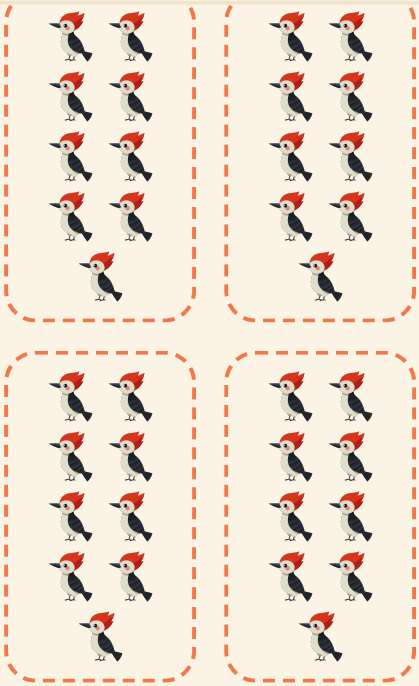

4 × 9 = ☐

4

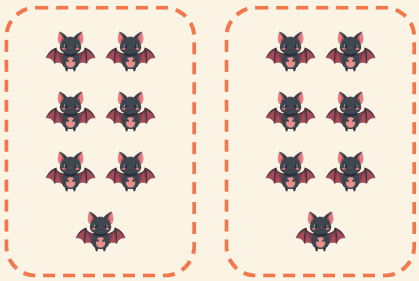

2 × 7 = ☐