Makkelijke groepen

Naam: _____ Datum: _____

Tel de gelijke groepen. Maak de keersom af.

1

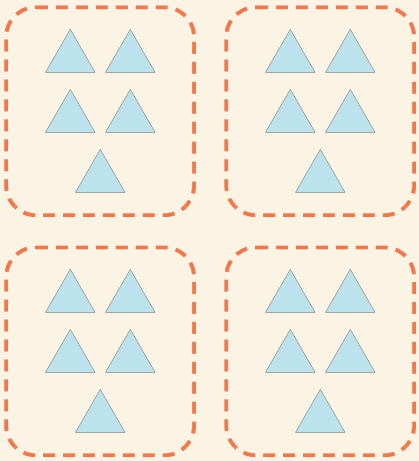

4 × 5 = ☐

2

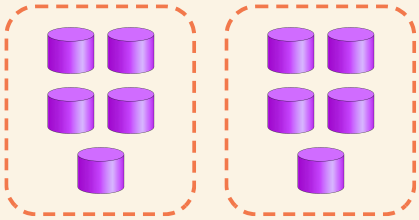

2 × 5 = ☐

3

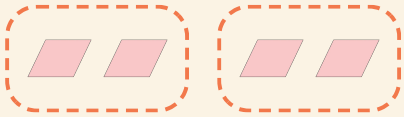

2 × 2 = ☐

4

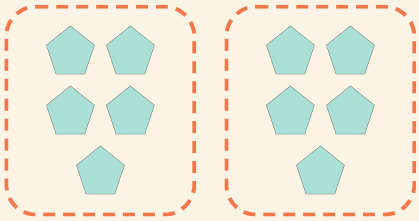

2 × 5 = ☐