# De ontbrekende factor

Naam: _____ Datum: _____

Kijk naar het rooster. Schrijf de ontbrekende factor op.

**1**

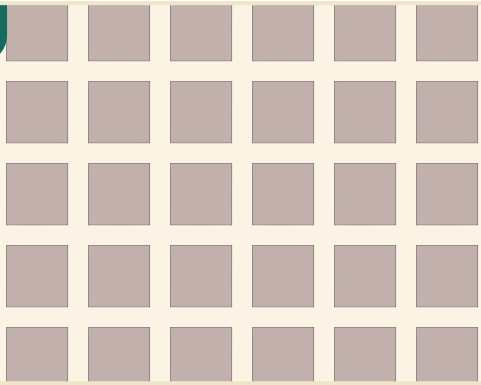

☐ × 6 = 30

**2**

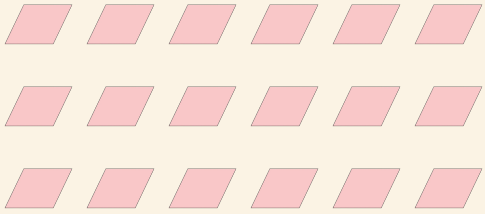

☐ × 6 = 18

**3**

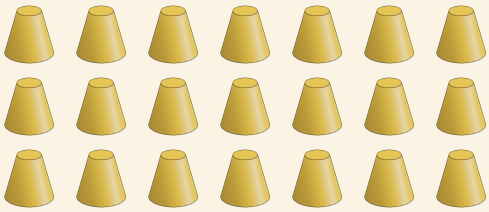

☐ × 7 = 21

**4**

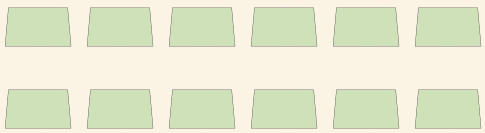

☐ × 6 = 12