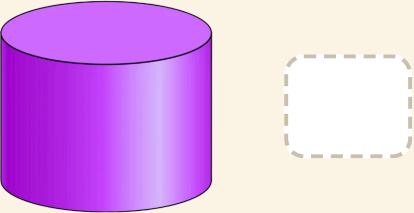


Tel de vlakken

Naam: _____ Datum: _____

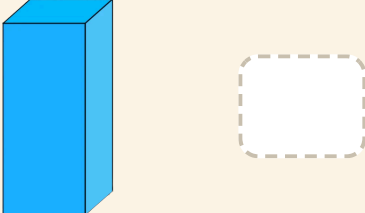
★ Schrijf op hoeveel platte vlakken elk lichaam heeft.

1




A purple cylinder is shown next to a dashed square outline, representing one of its flat faces.

2



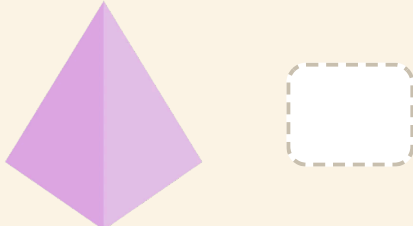
A blue rectangular prism is shown next to a dashed square outline, representing one of its flat faces.

3



A blue cube is shown next to a dashed square outline, representing one of its flat faces.

4



A purple pyramid is shown next to a dashed square outline, representing one of its flat faces.