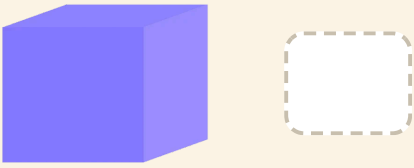


Tel de ribben

Naam: _____ Datum: _____

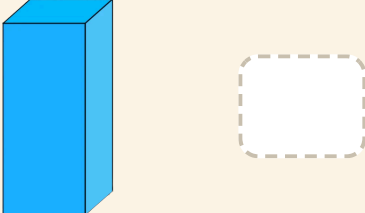
★ Schrijf op hoeveel ribben elk lichaam heeft.

1



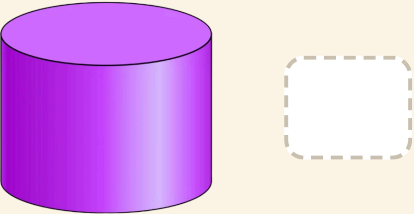
A purple cube is shown next to a dashed rectangular box for writing the number of edges.

2



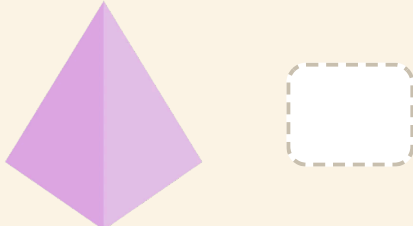
A blue rectangular prism is shown next to a dashed rectangular box for writing the number of edges.

3



A purple cylinder is shown next to a dashed rectangular box for writing the number of edges.

4



A purple pyramid is shown next to a dashed rectangular box for writing the number of edges.