


Loop langs de rand

Naam: _____ Datum: _____


★ Tel de hokjesranden rond elke rechthoek. Schrijf de omtrek op.

1




A 4x6 grid of light blue squares is shown on the left. To its right is a dashed rounded rectangle, intended for the student to write the perimeter of the grid.

2



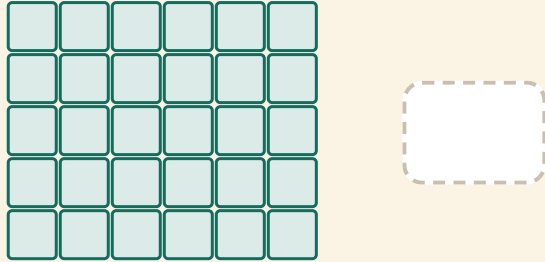
A 4x3 grid of light blue squares is shown on the left. To its right is a dashed rounded rectangle, intended for the student to write the perimeter of the grid.

3



A 3x7 grid of light blue squares is shown on the left. To its right is a dashed rounded rectangle, intended for the student to write the perimeter of the grid.

4



A 5x6 grid of light blue squares is shown on the left. To its right is a dashed rounded rectangle, intended for the student to write the perimeter of the grid.