Hoeveel spiegellijnen?

Naam: _____ Datum: _____

Schrijf op hoeveel spiegellijnen elke vorm heeft.

1

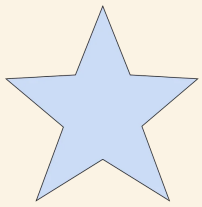

2

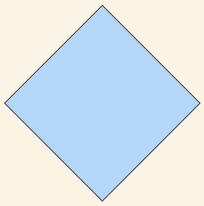

3

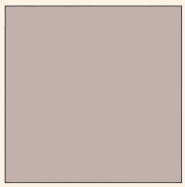

4

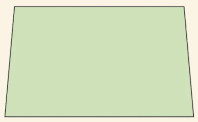

5

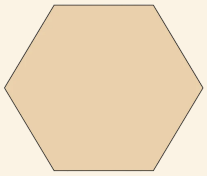

6

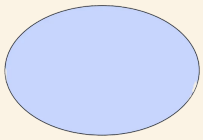