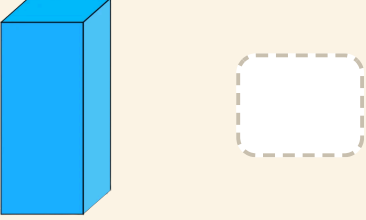


Tel de vlakken

Naam: _____ Datum: _____

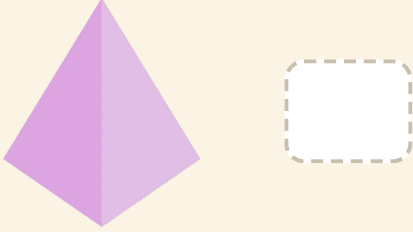
★ Schrijf op hoeveel platte vlakken elk lichaam heeft.

1




A blue rectangular prism is shown on the left. To its right is a dashed square box for writing the number of flat faces.

2



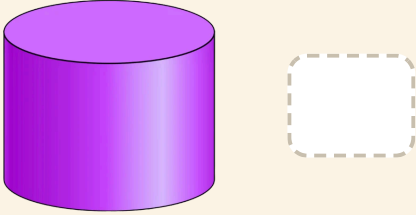
A purple pyramid is shown on the left. To its right is a dashed square box for writing the number of flat faces.

3



A blue cube is shown on the left. To its right is a dashed square box for writing the number of flat faces.

4



A purple cylinder is shown on the left. To its right is a dashed square box for writing the number of flat faces.