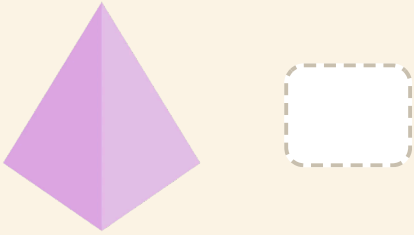


Tel de ribben

Naam: _____ Datum: _____

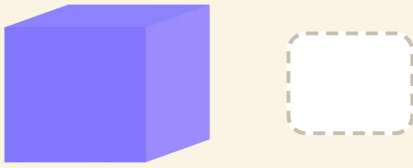
★ Schrijf op hoeveel ribben elk lichaam heeft.

1



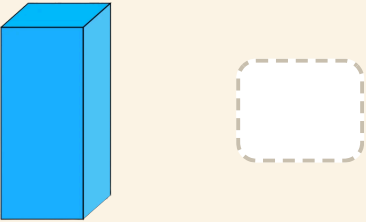
A purple pyramid is shown on the left. To its right is a dashed rectangular box intended for the student to write the number of edges.

2



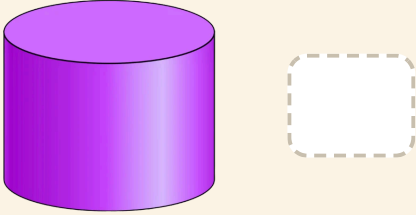
A blue cube is shown on the left. To its right is a dashed rectangular box intended for the student to write the number of edges.

3



A blue rectangular prism is shown on the left. To its right is a dashed rectangular box intended for the student to write the number of edges.

4



A purple cylinder is shown on the left. To its right is a dashed rectangular box intended for the student to write the number of edges.