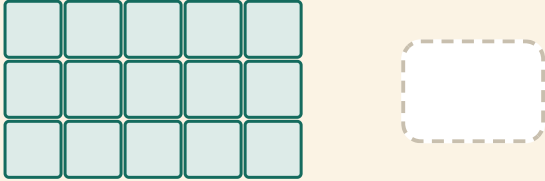


# Loop langs de rand

Naam: \_\_\_\_\_ Datum: \_\_\_\_\_


★ Tel de hokjesranden rond elke rechthoek. Schrijf de omtrek op.

1




A 3x5 grid of light blue squares is shown on the left. To its right is a dashed rounded rectangle, intended for the student to count the perimeter of the grid.

2



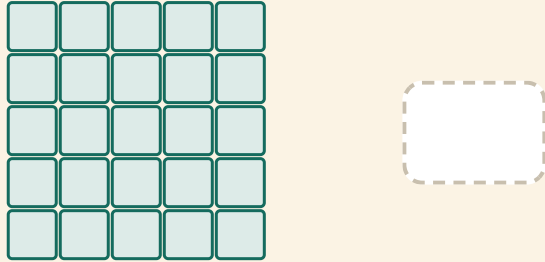
A 4x3 grid of light blue squares is shown on the left. To its right is a dashed rounded rectangle, intended for the student to count the perimeter of the grid.

3



A 3x3 grid of light blue squares is shown on the left. To its right is a dashed rounded rectangle, intended for the student to count the perimeter of the grid.

4



A 5x5 grid of light blue squares is shown on the left. To its right is a dashed rounded rectangle, intended for the student to count the perimeter of the grid.