Tel de zijden

Naam: _____ Datum: _____

Tel de zijden van elke vorm. Schrijf het getal op.

1

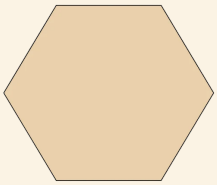

2

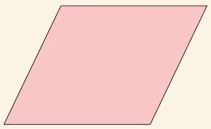

3

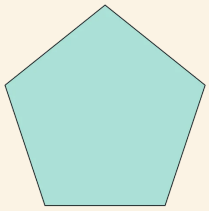

4

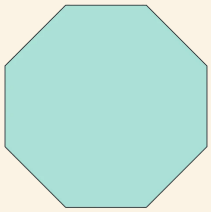

5

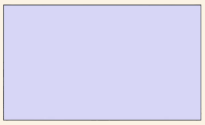

6

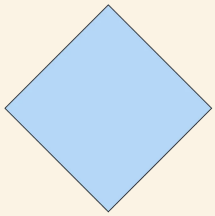