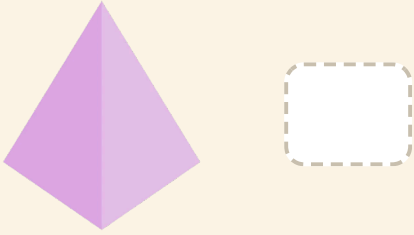


Tel de vlakken

Naam: _____ Datum: _____

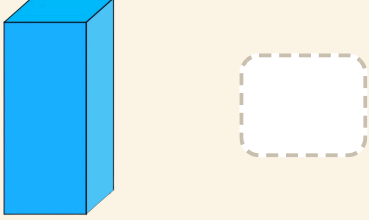
★ Schrijf op hoeveel platte vlakken elk lichaam heeft.

1



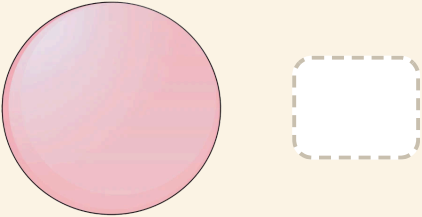
A purple pyramid is shown next to a dashed square box. The pyramid has four triangular faces. The box is intended for the student to write the number of flat faces.

2




A blue rectangular prism is shown next to a dashed square box. The prism has six rectangular faces. The box is intended for the student to write the number of flat faces.

3



A red sphere is shown next to a dashed square box. A sphere has no flat faces. The box is intended for the student to write the number of flat faces.

4



A purple cube is shown next to a dashed square box. The cube has six square faces. The box is intended for the student to write the number of flat faces.