Blokkentorens

Naam: _____ Datum: _____

Tel alle blokken in elke toren. Schrijf het totaal op.

1

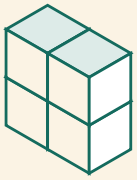

2

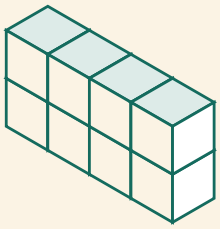

3

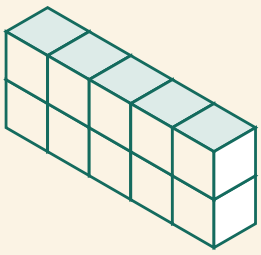

4

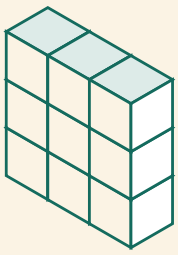