Schattenjacht

Volg de aanwijzingen en vind de schat!

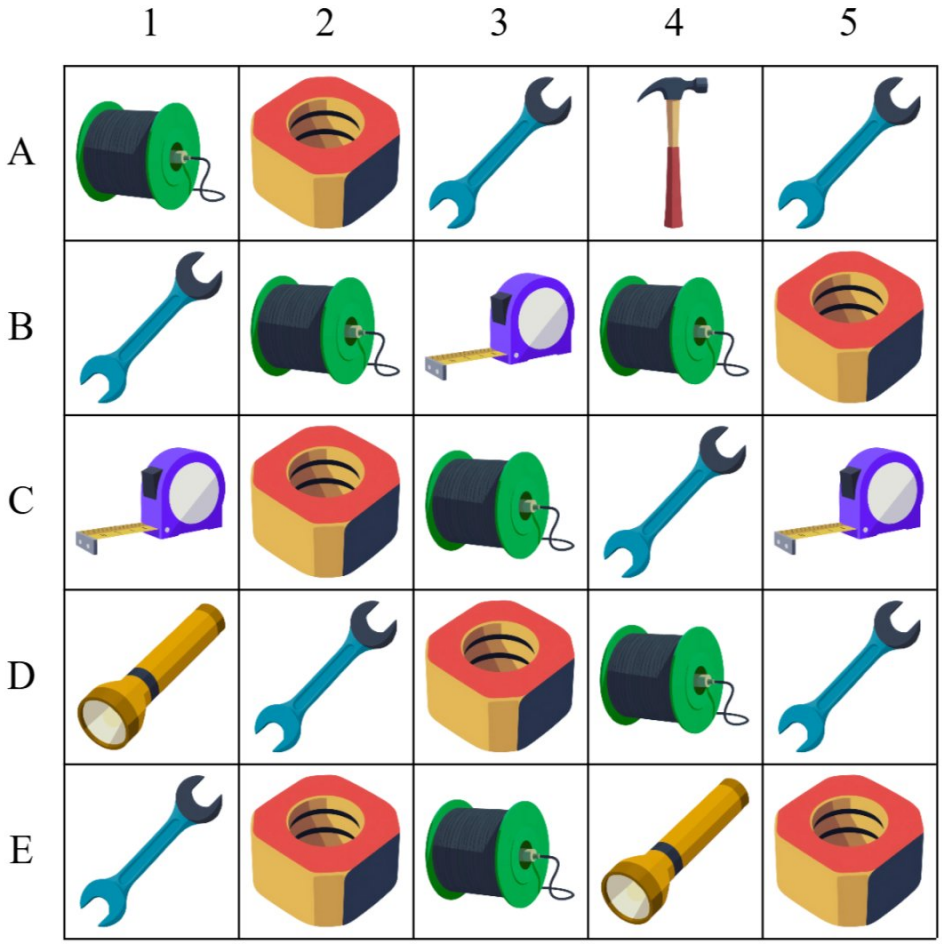

Begin bij B5.
Ga naar links 3 vakken.
Ga naar rechts 2 vakken.
Ga omlaag 3 vakken.
Ga naar links 1 vak Waar is de schat?

Made with LessonCraftStudio.com