Schattenjacht

Volg de aanwijzingen en vind de schat!

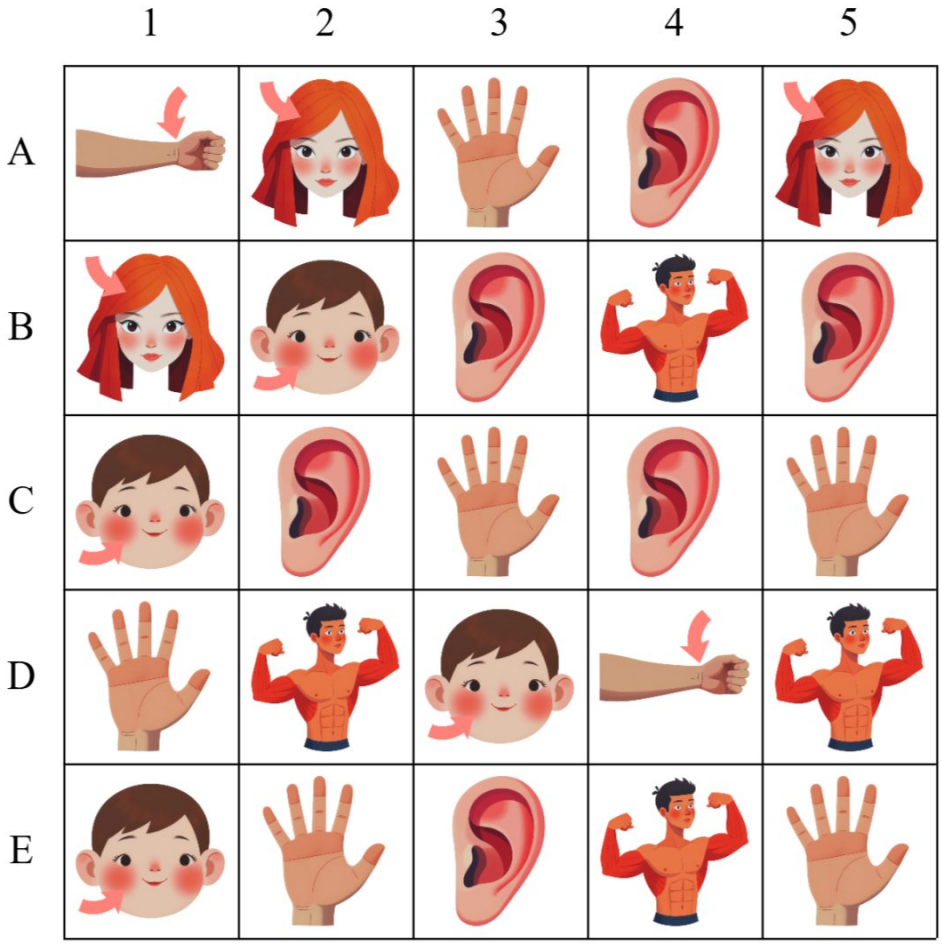

Begin bij C3.
Ga omhoog 1 vak.
Ga naar rechts 2 vakken.
Ga omlaag 3 vakken.
Ga omhoog 2 vakken Waar is de schat?

Made with LessonCraftStudio.com