Schattenjacht

Volg de aanwijzingen en vind de schat!

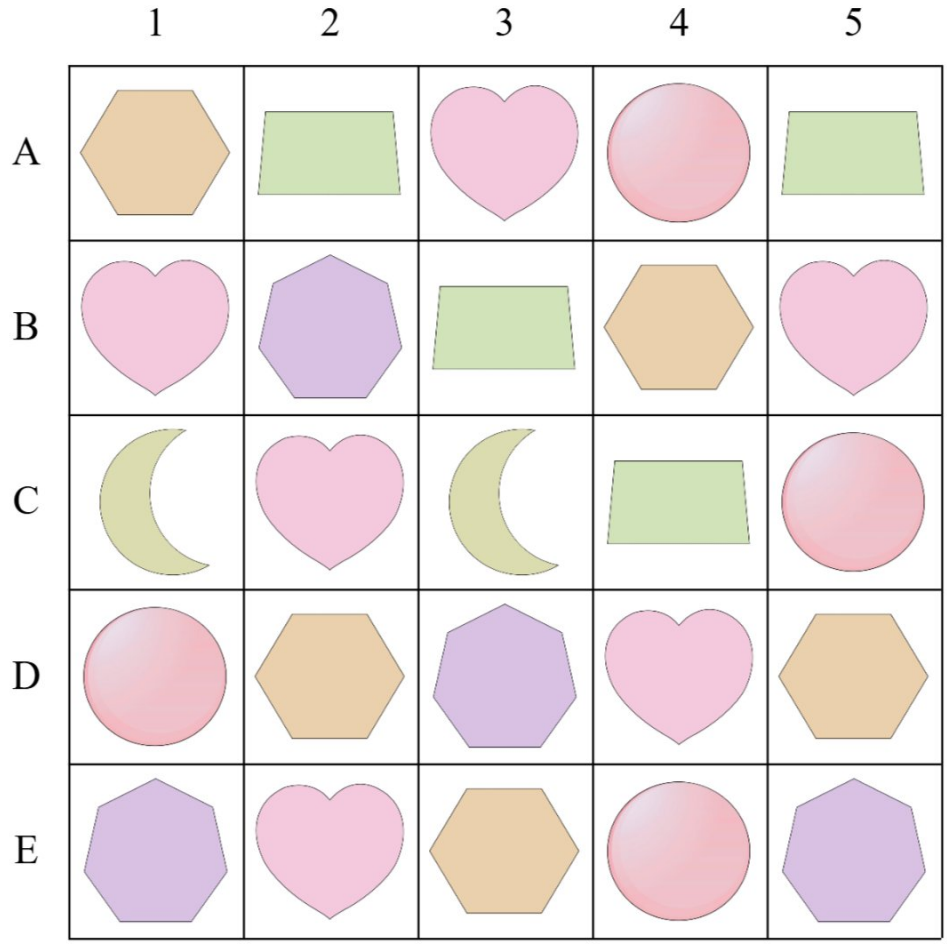

Begin bij C3.
Ga omhoog 1 vak.
Ga omlaag 2 vakken.
Ga omhoog 1 vak.
Ga naar links 2 vakken Waar is de schat?

Made with LessonCraftStudio.com