Schattenjacht

Volg de aanwijzingen en vind de schat!

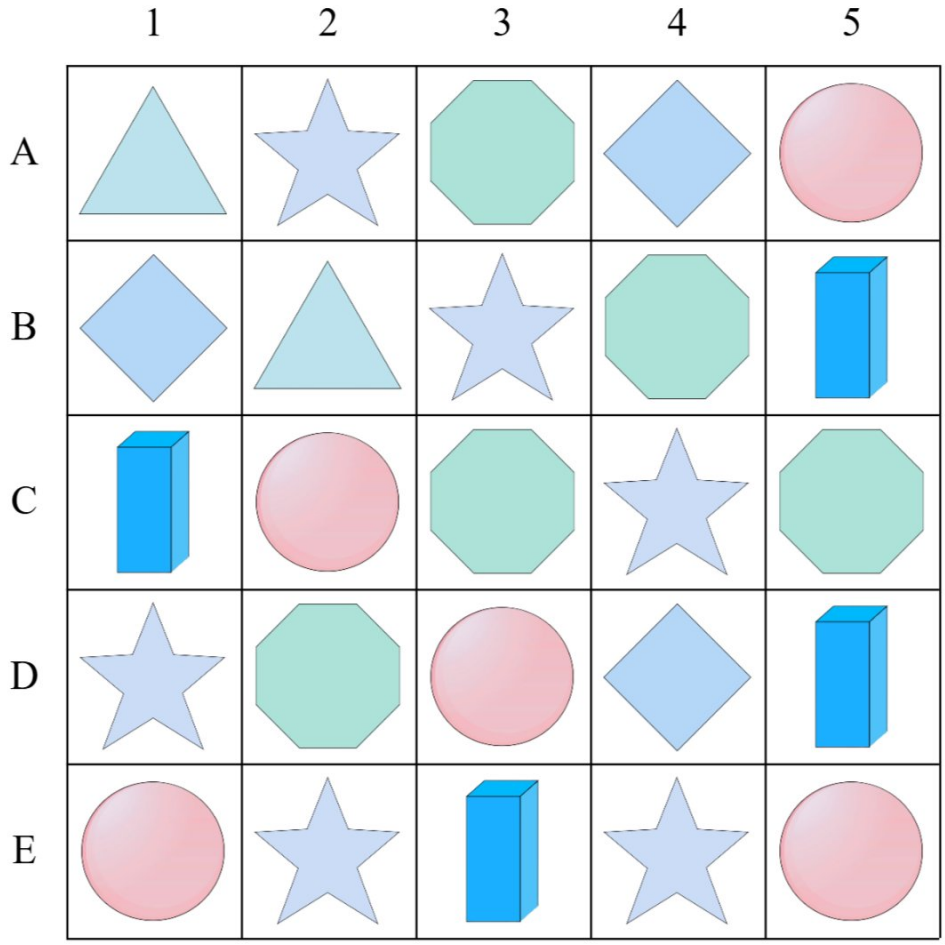

Begin bij B3.
Ga naar het zuiden 2 vakken.
Ga naar het westen 2 vakken.
Ga naar het oosten 3 vakken.
Ga naar het westen 3 vakken Waar is de schat?

Made with LessonCraftStudio.com